Financial Literacy

How much does Pepi Elephant have in each purse?

1.

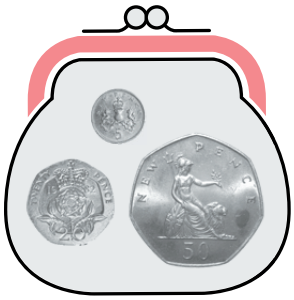

2.

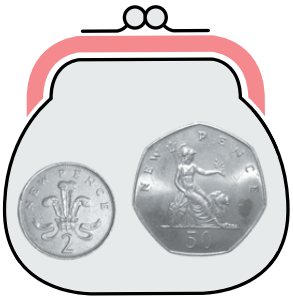

3.

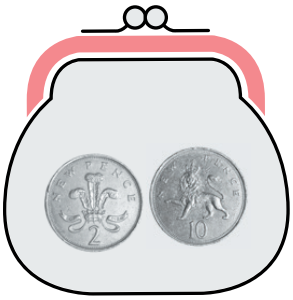

4.

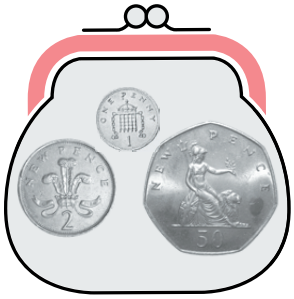

5.

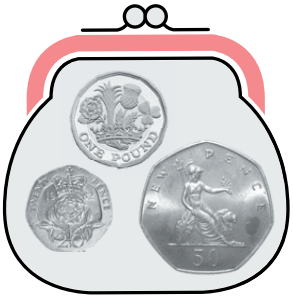

6.

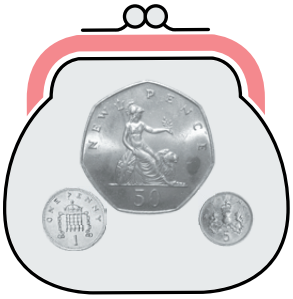

7.

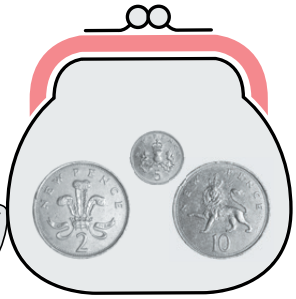

8.

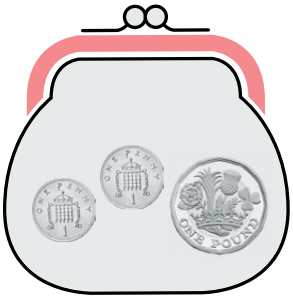

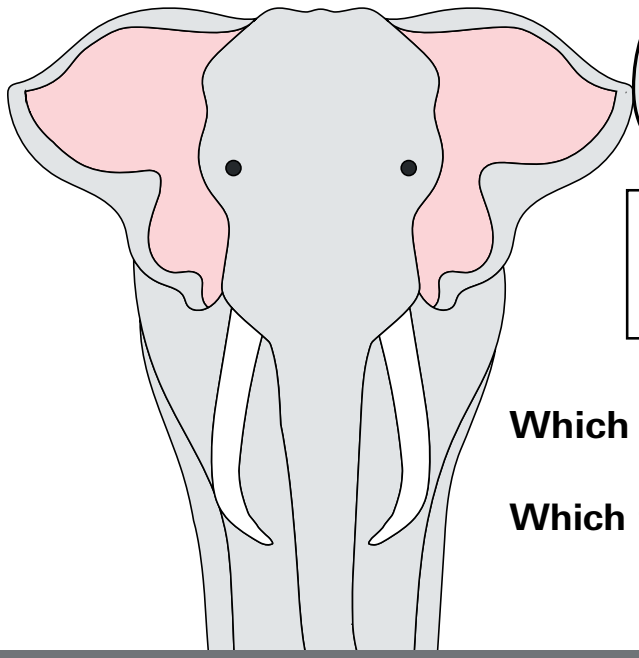

Which purse has the least money in it?

Which purse has the most money in it?

Name: